MAHA BODHI SCHOOL

2024 SCIENCE REVIEW 1

PRIMARY THREE

Name : _____( ) Date : 24 April 2024

Class : Primary 3 _____

Duration : 40 min **Marks:** / 30

Parent's signature : _____

Section A : [8 x 2 marks = 16 marks]
For each question from 1 to 8, four options are given. One of them is the correct answer. Make your choice (1, 2, 3 or 4). **Write your answer in the bracket.**

1.

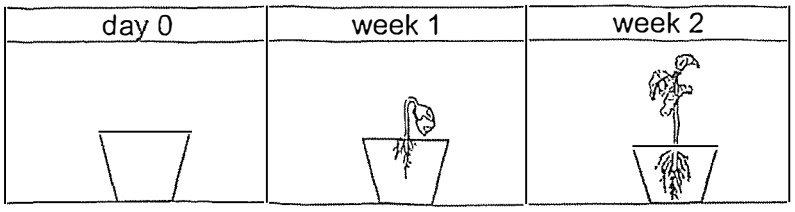

Adam planted a green bean and observed it for two weeks. He recorded his observations in a table below.

Based on the observation above, which of the following characteristics of living things did he observe?

(1) Living things grow.

(2) Living things reproduce.

(3) Living things respond to changes.

(4) Living things need air, food, and water to survive.

( )

2. Which of the following statements is true for all plants?

(1) All plants are green.

(2) All plants bear fruits.

(3) All plants make their own food.

(4) All plants reproduce by spores. ( )

Marks : / 4

3. Which of the following is a common characteristic of an insect and an amphibian?

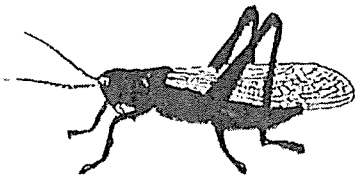

insect

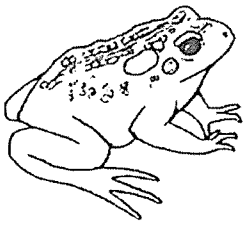

amphibian

(1) They live on land only.

(2) They are warm-blooded.

(3) They reproduce by laying eggs.

(4) They have the same type of body covering.

( )

4.

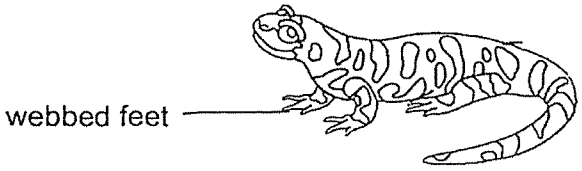

The diagram below shows animal E with webbed feet.

The table below shows how animals can be grouped.

	Gives birth	Lays eggs
Can swim	A	B
Cannot swim	C	D

Which letter A, B, C or D best represents animal E in the table above?

(1) A

(2) B

(3) C

(4) D

( )

Marks : / 4

5. Which of the following statements about fungi and bacteria are true?

A. They can reproduce.

B. They can be useful to us.

C. All of them are microorganism.

D. They do not need food to survive.

(1) A and B only

(2) C and D only

(3) B and D only

(4) A and C only

( )

6. Study the table below.
A (✓) shows that the characteristic is present while a (✕) shows that the characteristic is not present.

	Living things			
Characteristics	**E**	**F**	**G**	**H**
has spore bags	✓	✓	✕	✕
can move from one place to another	✕	✕	✕	✓
can make its own food	✓	✕	✓	✕

Which of the organisms above, E, F, G or H, represents a flowering plant?

(1) E

(2) F

(3) G

(4) H

( )

Marks : / 4

7. Study the classification table and the three animals, J, K and L.

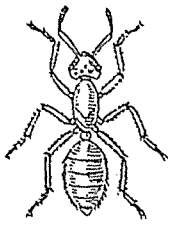

Animal J

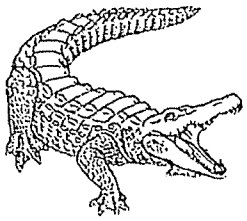

Animal K

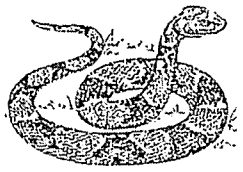

Animal L

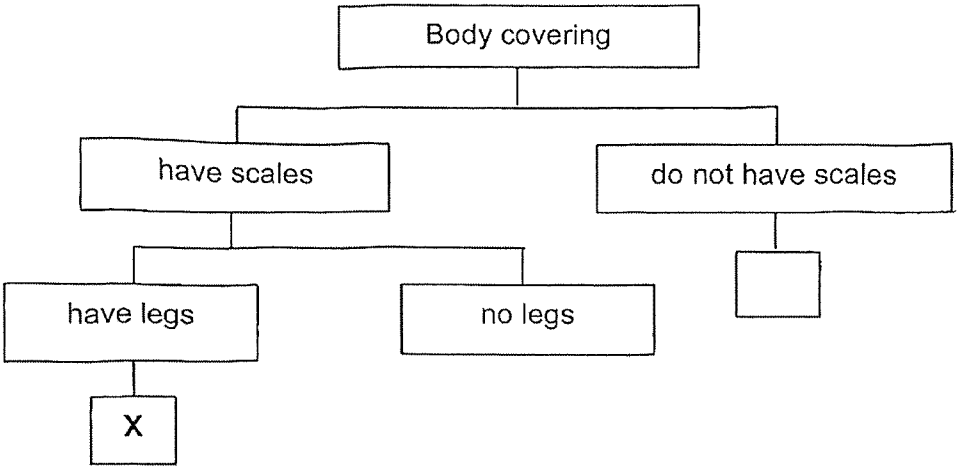

Which of the following shows the correct classification of animals J, K and L in boxes X and Y?

	X	Y
(1)	L	J
(2)	K	J
(3)	J	L
(4)	K	L

( )

Marks : / 2

8.

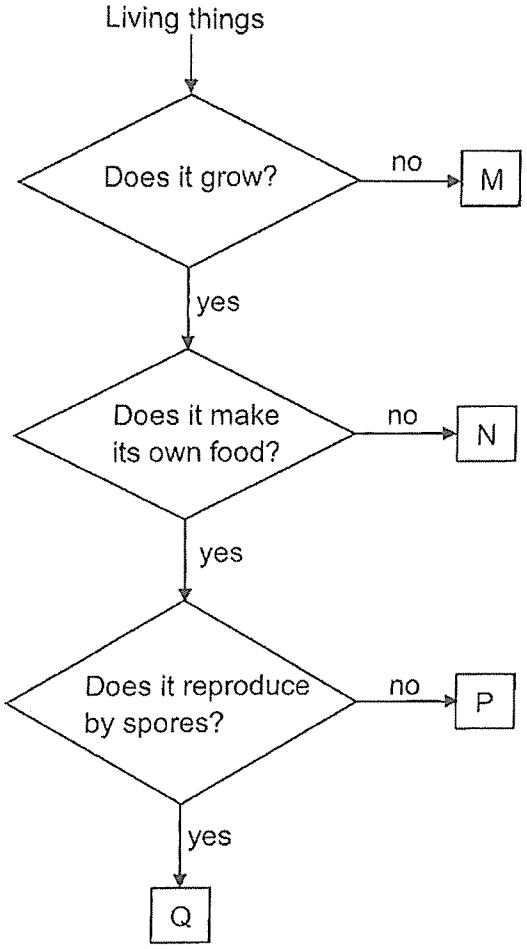

Study the flowchart below.

Which one of the living things above, M, N, P or Q, represents a fungi?

(1) M
(2) N
(3) P
(4) Q

( )

Marks : / 2

SECTION B : [14 marks]
For questions 9 to 12, write your answers in this booklet.

The number of marks available is shown in the brackets [ ] at the end of each question or part-question.

9.

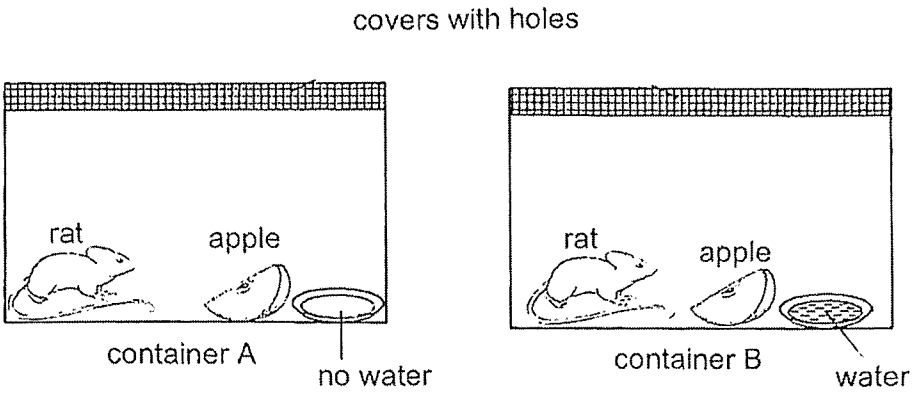

The diagrams below show two containers, A and B containing a rat each.

(a) Why were covers with holes used for the containers? [1]

(b) Someone knocked on the container. During this time, the rats jumped and moved away from the knocking.
What characteristics of living things did the rats show? [1]

(c) The rat in one of the containers died after 1 week.
In which container, A or B, did the rat die? Explain your answer. [2]

Marks: / 4

10.

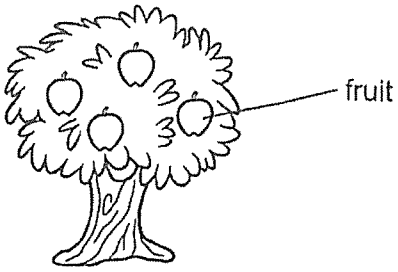

Jason went for a walk along the park and spotted a tree. He drew the tree as shown below.

(a) State which group of plants the tree above belongs to. [1]

_____

(b) Give a reason for your answer in (a). [1]

_____

(c) State the difference between how the tree and a fern reproduce. [1]

_____

_____

Marks: / 3

11. Raine observed an animal during her trip to the zoo and made the following statements about the animal.

- Animal C lives on land.
- Animal C is cold-blooded.
- Animal C has a dry scaly skin as its outer covering.

(a) (i) Which animal group does animal C belong to? [1]

Animal group: _____

(ii) State one other characteristic that animals in the same animal group as animal C have. [1]

_____

_____

Study the flowchart below.

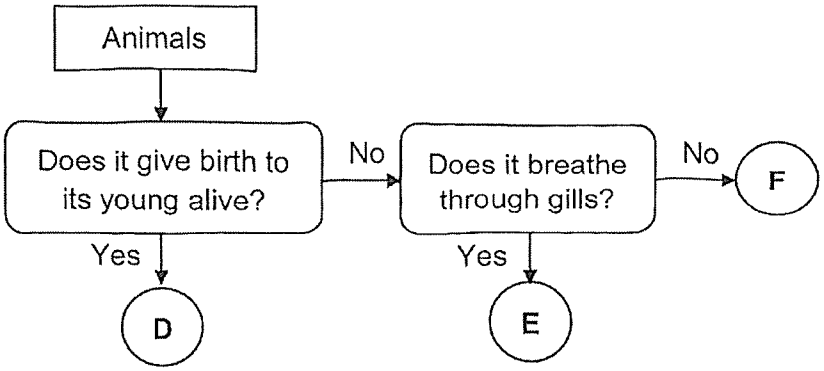

(b) (i) Based on the flowchart, state one difference between animals E and F. [1]

_____

_____

(ii)

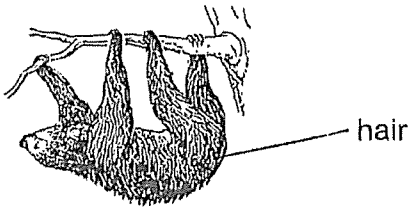

Observe the animal shown below.

Based on your observations, which animal, D, E or F would this animal most likely be? [1]

_____

Marks: / 4

80

12. Rahul conducted an experiment as shown below. There were two similar bread slices, S and T. He sprinkled some water on bread S. Then, he placed both breads in a bag and left them next to a window.

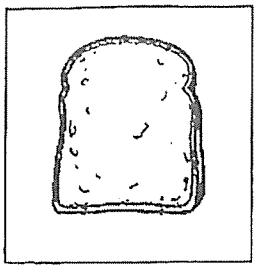

Bread S with water sprinkled

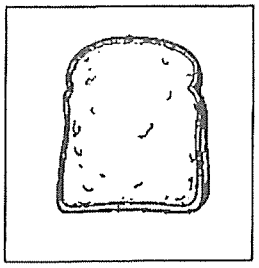

Bread T with water removed

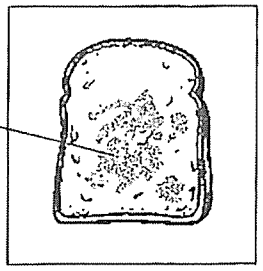

After a week, he spotted grey living thing X growing on one of the breads as shown below.

(a) What is the grey living thing X? [1]

_____

(b) Which bread S or T would have living thing X growing on it? [1]

_____

(c) Give a reason why living thing X grew on one bread and not the other. [1]

_____

_____

_____

Marks: / 3

~ END OF PAPER ~

SCHOOL : MAHA BODHI SCHOOL
LEVEL : PRIMARY 3
SUBJECT : SCIENCE
TERM : 2024 WA1

Q1)	1
Q2)	3
Q3)	3
Q4)	2
Q5)	1
Q6)	4
Q7)	2
Q8)	2
Q9)	a) To allow air to enter for the rat to breathe. b) The rats showed that living things respond to changes. c) The rat died in container A. Living things need water to survive and as their was no water in container A the rat in container A died.
Q10)	a) The tree above belongs to the flowering plant group. b) If the tree above is a flowering plant, the tree would have flowers that will turn into fruits and as the free above has fruits, the tree is a flowering plant. c) The tree reproduces by seeds while a fern reproduces by spores.
Q11)	a)i)Reptile ii)They reproduce by laying eggs. /They breathe through lungs. b)i)Animal E breathes through gills while animal F does not breathe through gills. ii)This animal would most likely be animal D.
Q12)	a) They grey living thing X is bread mould. b) Bread S would have living thing X. c) Bread S has water but T done not have water. Mould needs water to grow.